Level 1

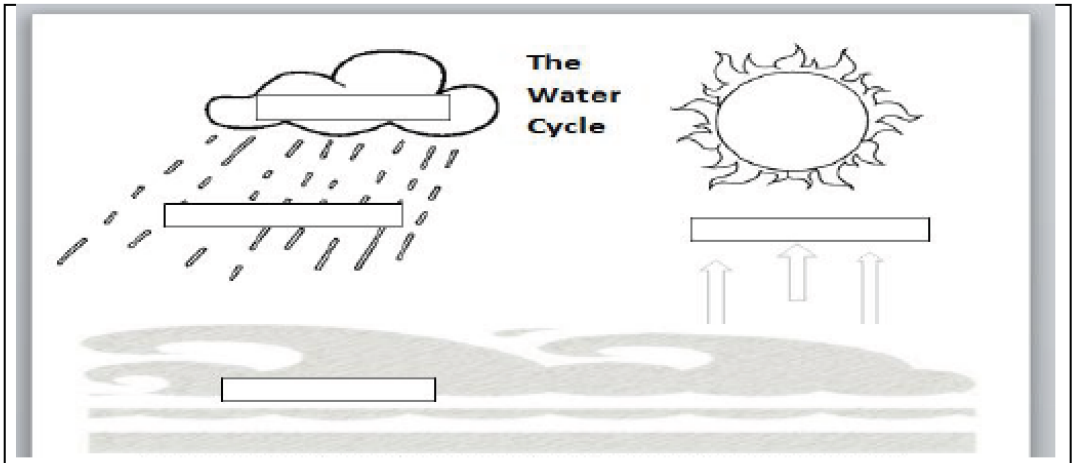

1. **Write what you learned about the different forms of water and how they travel in each water cycle stage o complete your KWL chart.**

The water changes from a liquid to a gas in the _____ phase.

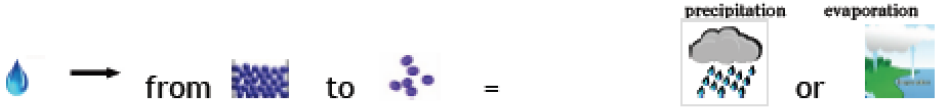

The water changes from a gas to a liquid in the _____ phase.

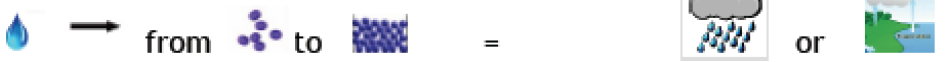

The water falls as a solid or liquid in the _____ phase.

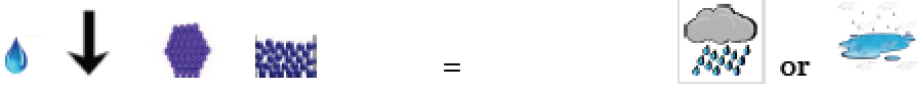

The water sits together as a solid or liquid in the _____ phase.

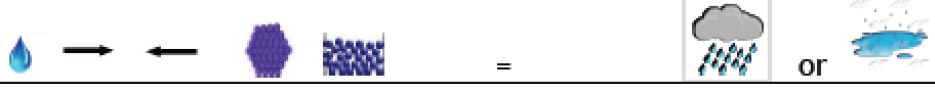